




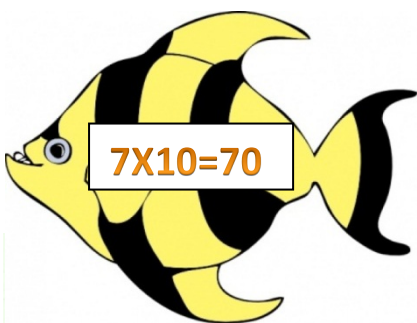
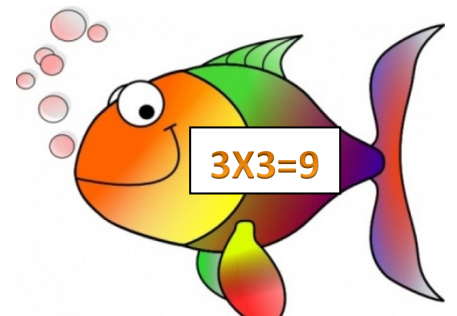
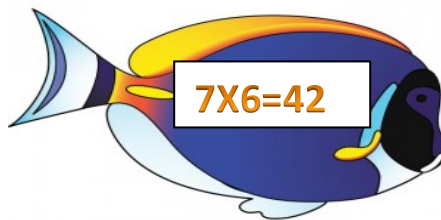


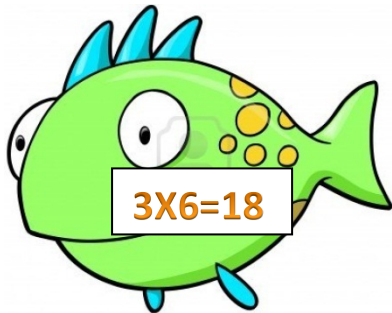
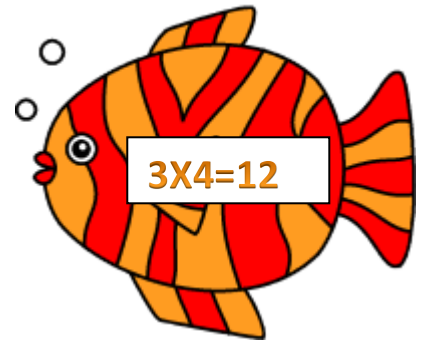

# ΕΠΑΝΑΛΗΨΗ ΣΤΟΝ ΠΟΛΛΑΠΛΑΣΙΑΣΜΟ ΚΕΦ: 24-28

ΟΝΟΜΑΤΕΠΩΝΥΜΟ: .....


ΗΜΕΡΟΜΗΝΙΑ: .....



1. Να κάνεις σωστά τους πολλαπλασιασμούς, ώστε να είναι χαρούμενα τα ψαράκια:



2. Να συμπληρώσεις τους στόχους:



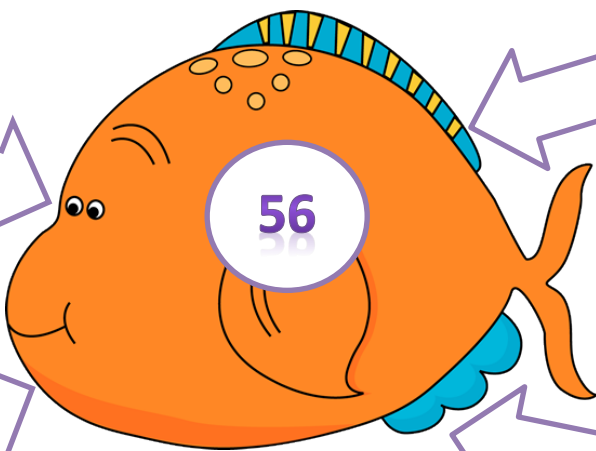
A yellow cartoon fish with purple fins and a white circle containing the number 72. It is surrounded by four arrows pointing towards it, each containing a math problem.

$9 \times 9 = 81 - 9$

$8 \times 9 = 72 - 0$

$7 \times 9 = 63 + 9$

$6 \times 9 = 54 + 18$




An orange cartoon fish with blue fins and a white circle containing the number 56. It is surrounded by four arrows pointing towards it, each containing a math problem.

$10 \times 6 = 60 - 4$

$8 \times 8 = 64 - 8$

$6 \times 8 = 48 + 8$

$8 \times 7 = 56 + 0$



A yellow and orange striped cartoon fish with a white circle containing the number 48. It is surrounded by four arrows pointing towards it, each containing a math problem.

$4 \times 10 = 40 + 8$

$7 \times 7 = 49 - 1$

$5 \times 10 = 50 - 2$

$9 \times 5 = 45 + 3$